Série verte - Géométrie

UN MAX DE TRIANGLES

Jules assure à ses amis que son rectangle est celui qui contient le plus de triangles.

Pouvez-vous vérifier et dire combien chaque rectangle contient de triangles?

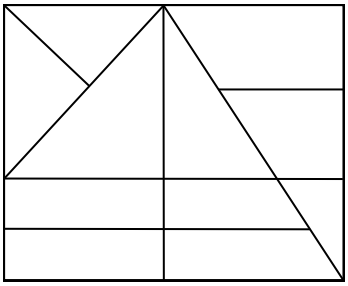

Rectangle de Jules

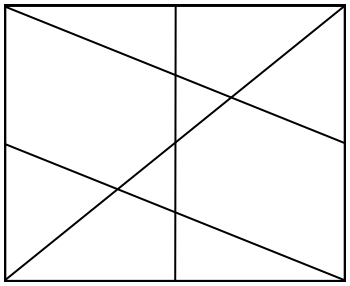

Rectangle de Marie

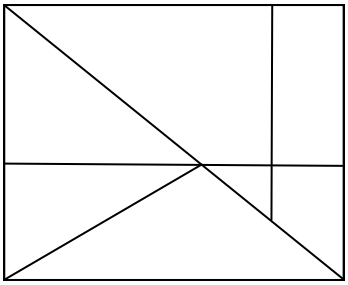

Rectangle de Sofiane

Issu de Rallye Math Dieppe 2007

Solution Série verte - Géométrie

UN MAX DE TRIANGLES

Voici le nombre de triangles contenus dans chacun des rectangles.

Jules11

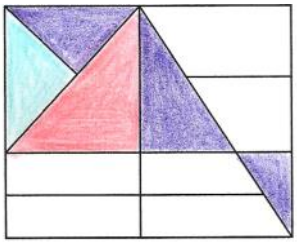

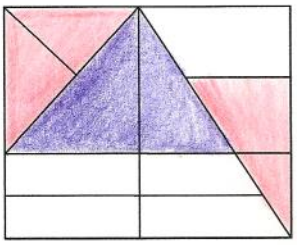

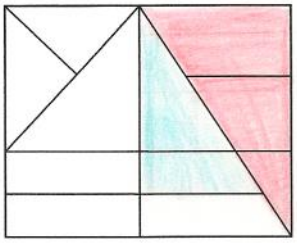

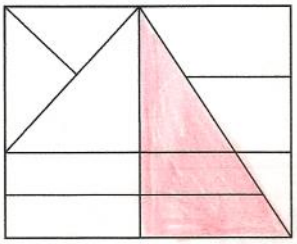

Marie16

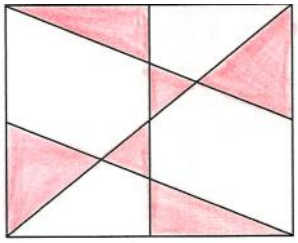

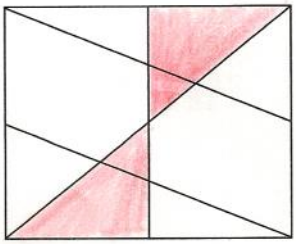

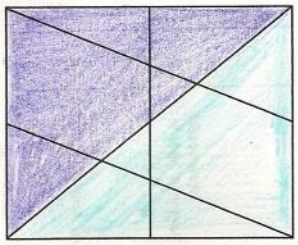

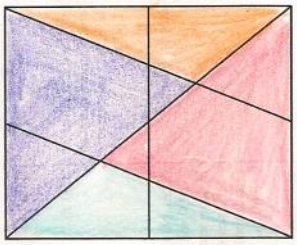

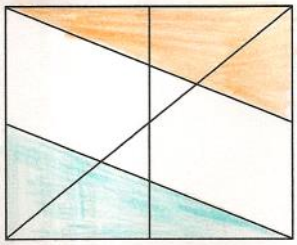

Sofiane9

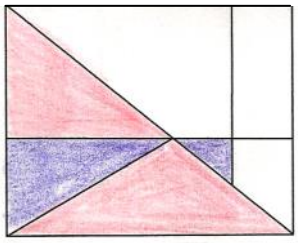

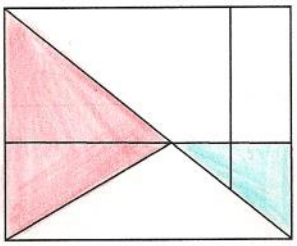

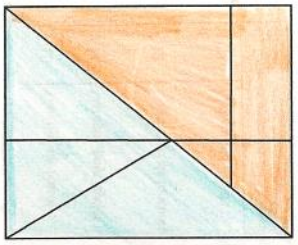

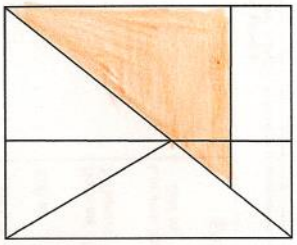