Les quadrilatères

Reproduire et tracer des quadrilatères

Date :

1

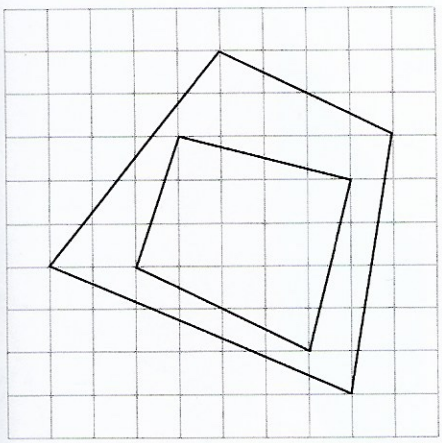

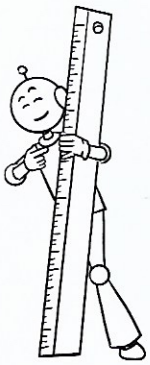

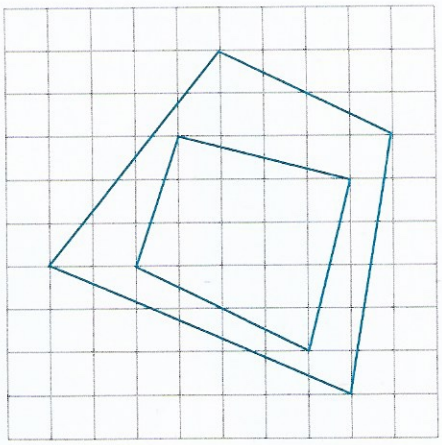

Reproduis ces deux quadrilatères.

2 Lis les consignes, puis trace.

a.

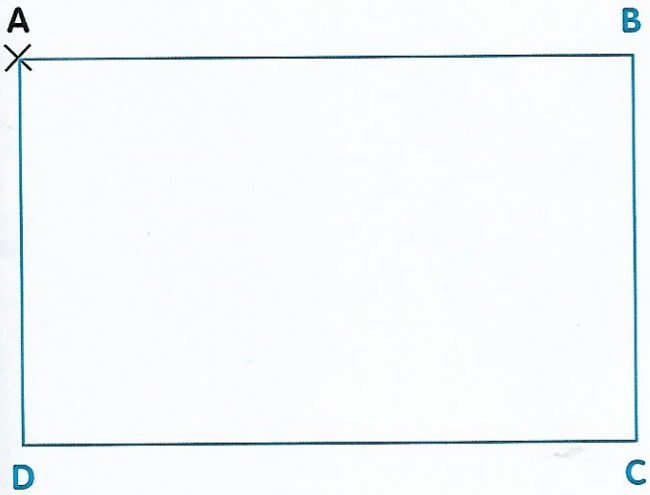

Trace un rectangle ABCD de 8 cm de long et 5 cm de large.

b.

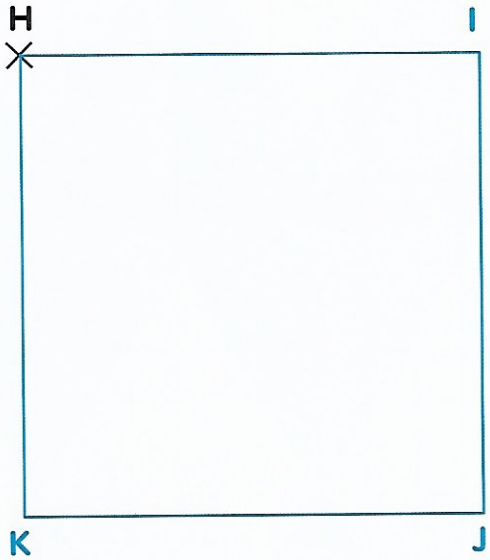

Trace un carré HIJK de 6 cm de côté.

c.

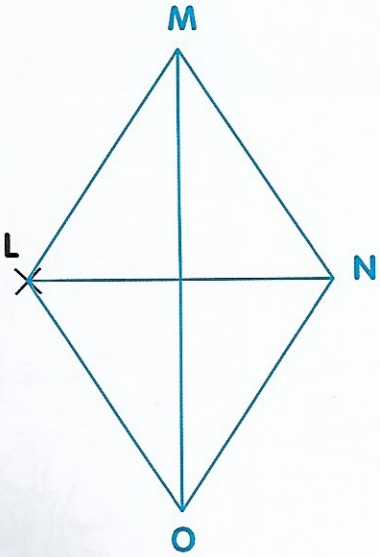

Trace un losange LMNO dont les diagonales mesurent 4 cm et 6 cm.

d.

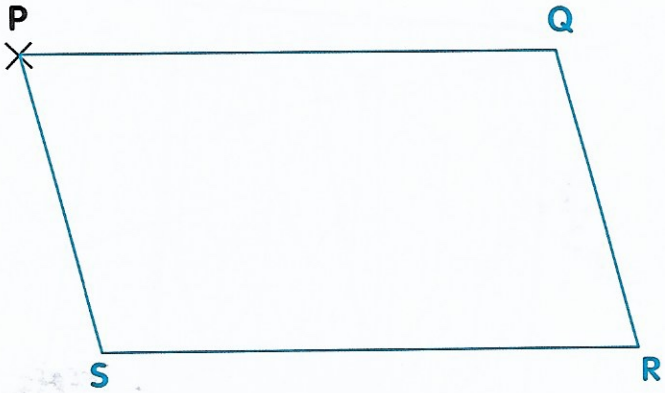

Trace un parallélogramme PQRS de 4 cm de large et 7 cm de long.