Géométrie CM1

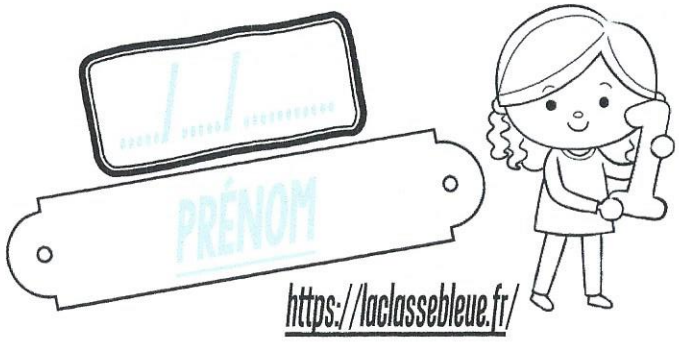

①

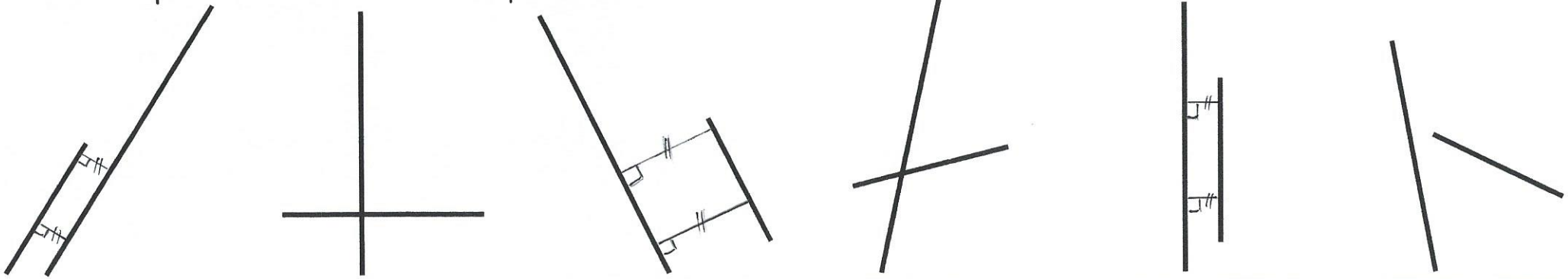

Ces couples de droites **sont-ils parallèles** ?

Oui Non | Oui Non | Oui Non | Oui Non | Oui Non | Oui Non

②

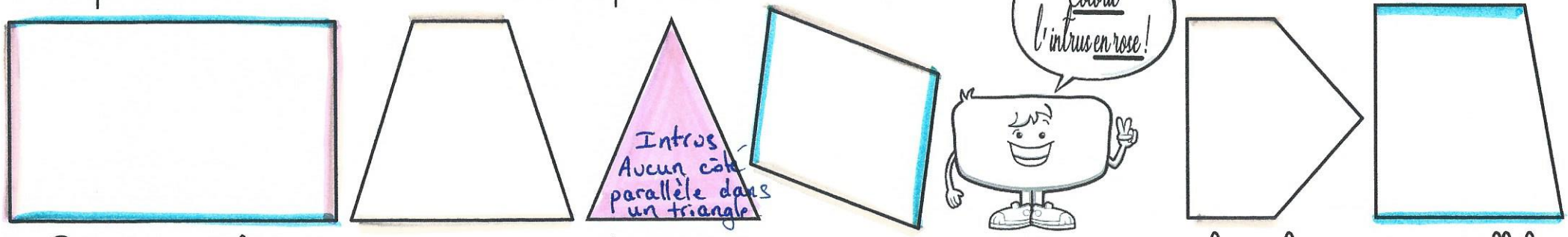

Repasse de la même couleur **les côtés parallèles entre eux**.

③ Dans ton cahier, **trace un carré** de 6 carreaux de côté, puis **repasse en couleur les côtés parallèles entre eux**.

Géométrie/Droites parallèles