Retrouver les angles droits dans des triangles

1

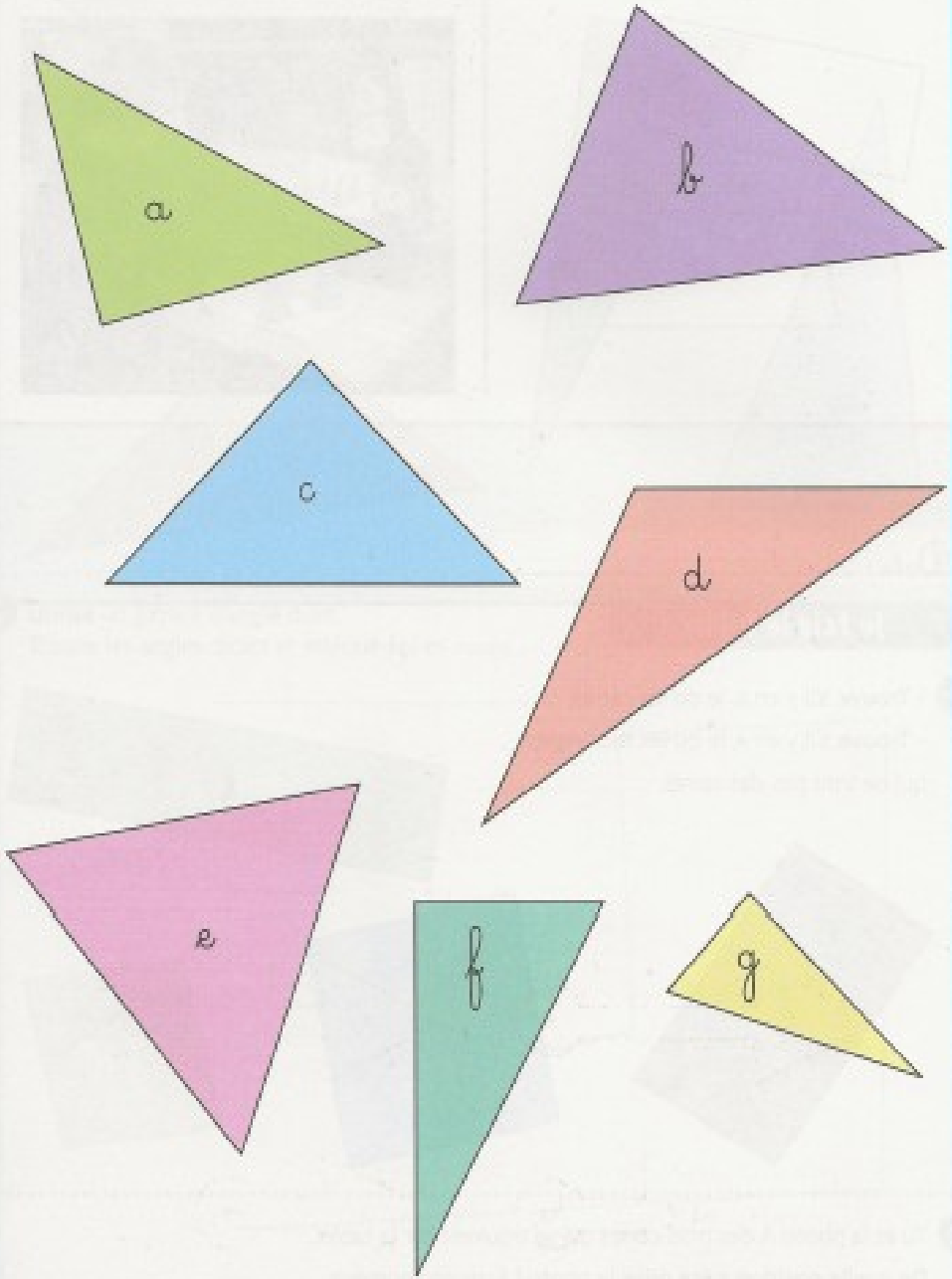

Utilise un gabarit d'angle droit.
Trouve les angles droits et marque-les en rouge.

Retrouver les angles droits

Pour les exercices **1** et **2** utilise un gabarit d'angle droit.

1

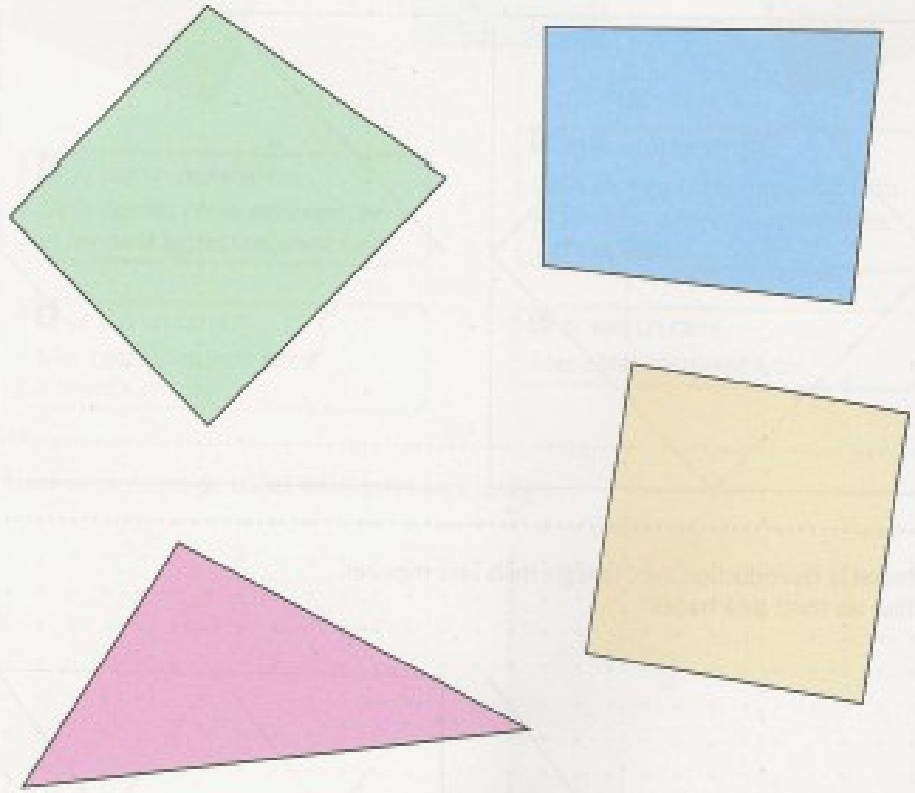

Trouve les angles droits et marque-les en rouge.

2

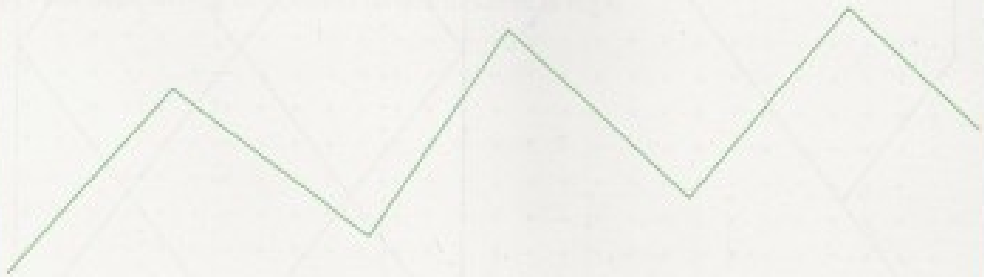

Trouve les angles droits et marque-les en rouge.