Mardi 12 mai

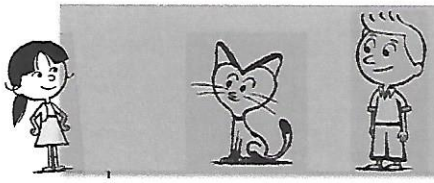

Géométrie

Fiche 4

Les solides

1

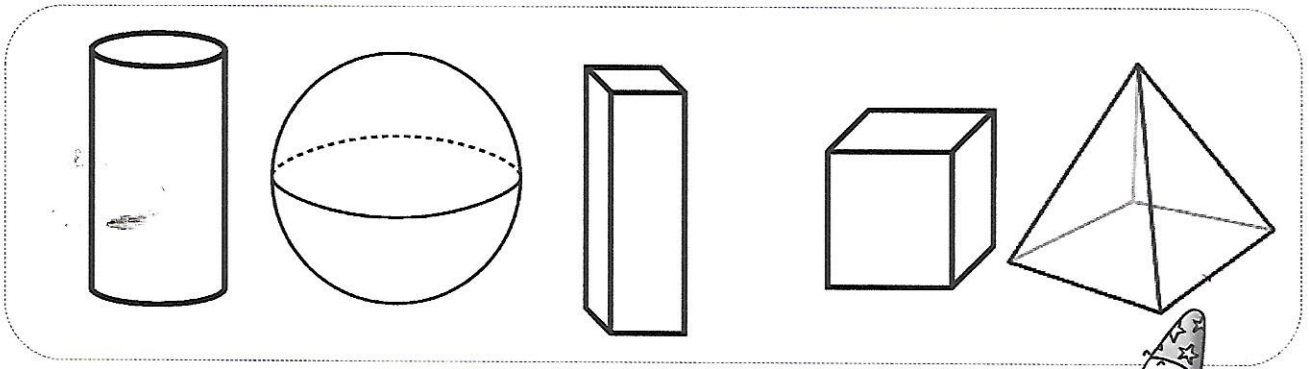

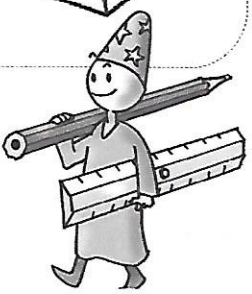

Je barre les solides qui ne roulent pas.

2 Je compte le nombre de faces de chaque solide

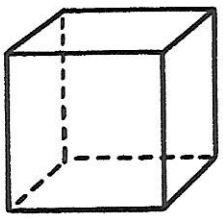

_____ faces

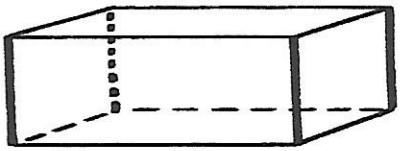

_____ faces

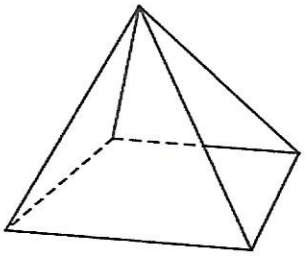

_____ faces

3 Je marque les sommets en bleu et je compte leur nombre pour chaque solide.

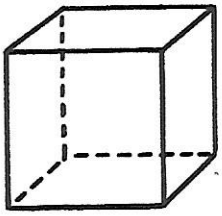

_____ sommets

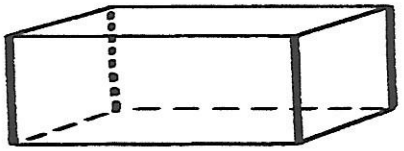

_____ sommets

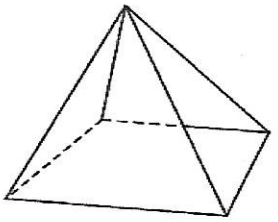

_____ sommets