Prénom : _____ Date : _____

Quadrillages	Repérer les nœuds	

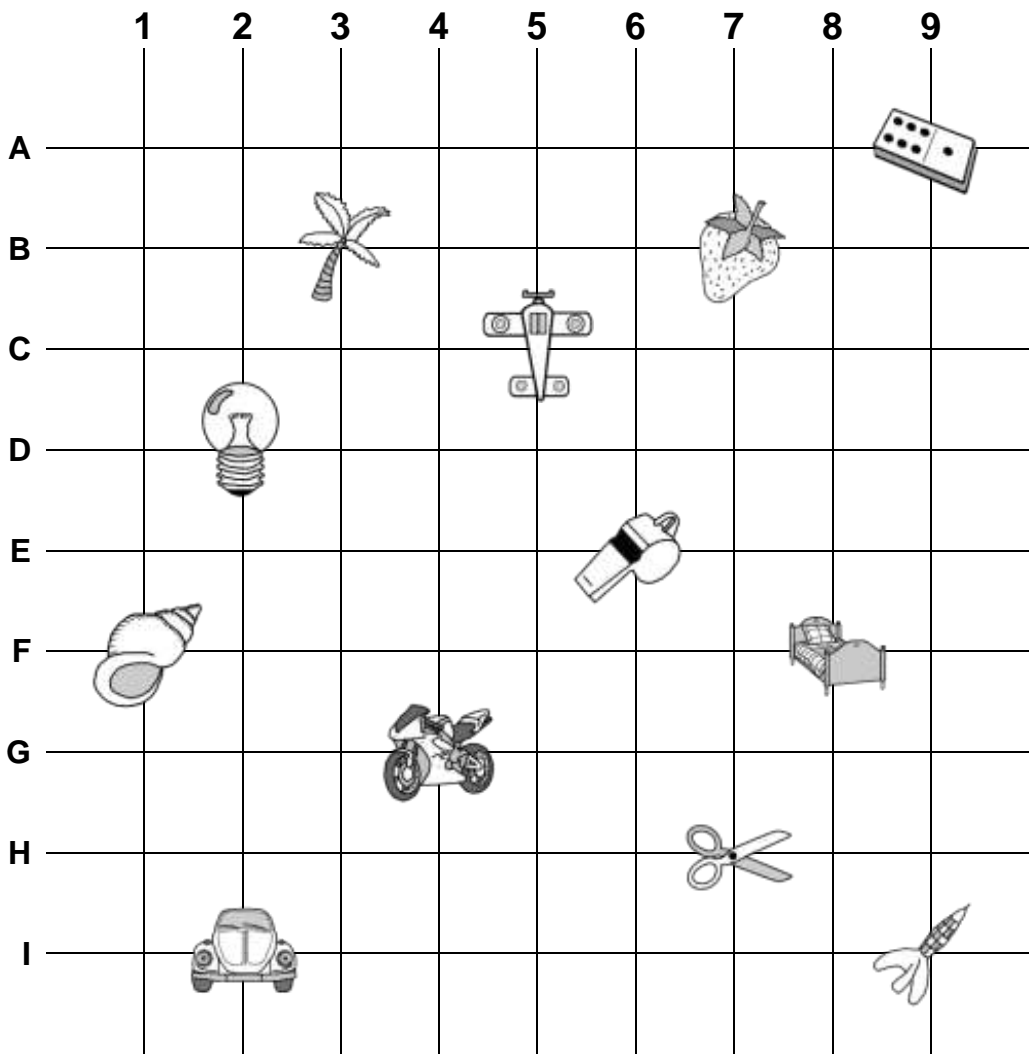

Trouve les coordonnées de chaque objet.

(___ , ___)	(___ , ___)	(___ , ___)
(___ , ___)	(___ , ___)	(___ , ___)
(___ , ___)	(___ , ___)	(___ , ___)
(___ , ___)	(___ , ___)	(___ , ___)

Reproduction interdite hors du cadre de la classe

© Les coccinelles